The 3 Trees by Gabriel Ringlet (Pauline)

Book Report

Name: _____

Title: _____

Author: _____

Illustrator: _____

What did your favorite tree carry?

_____

Draw a picture of your favorite part of the book:

Rate the book:

1 ☹ 2 😐 3 ☺

☆ ☆ ☆

Book Report

Name: _____

Title: _____

Author: _____

Illustrator: _____

Draw a picture of your favorite part of the book:

Rate the book:

1 ☹ 2 😐 3 ☺

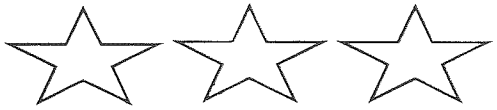

Adding using pictures

Kindergarten Addition Worksheet

Count the circles. Write the numbers. Find the sum.

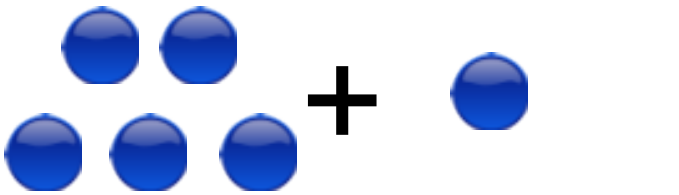

___ + ___ = ___

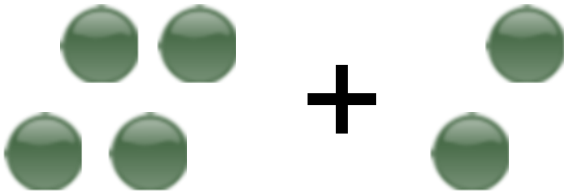

___ + ___ = ___

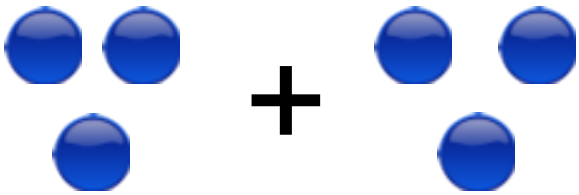

___ + ___ = ___

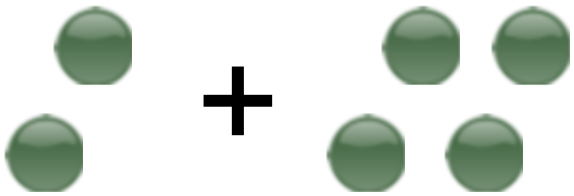

___ + ___ = ___

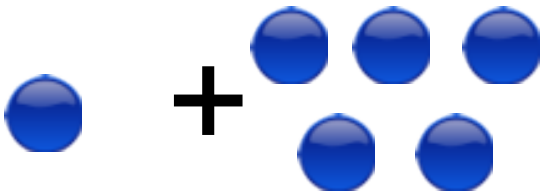

___ + ___ = ___

Patterns with geometric shapes

Kindergarten Simple Math Patterns Worksheet

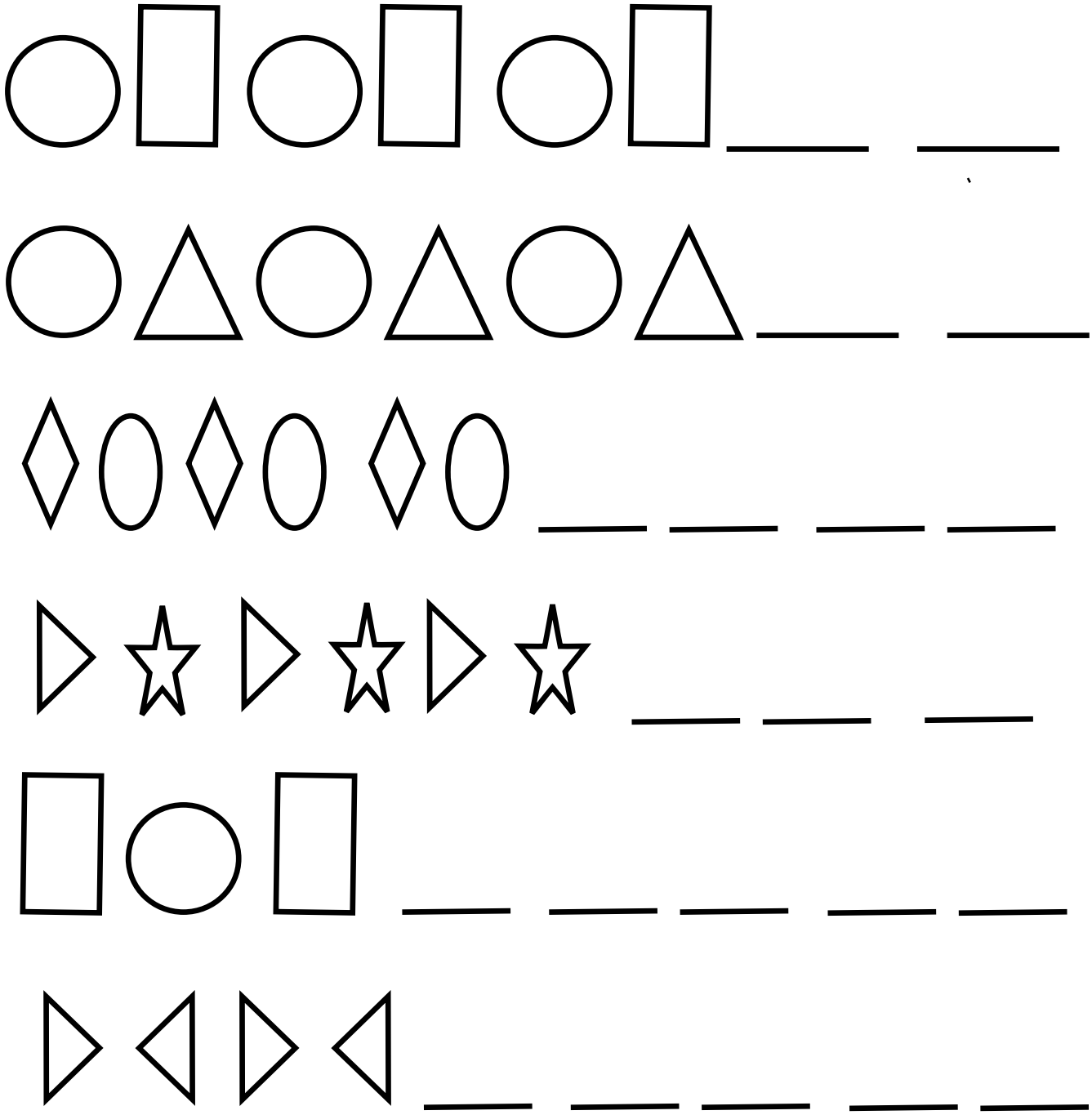

Complete the patterns:

Choose group with most / least objects

Kindergarten More-than-Less-than Worksheet

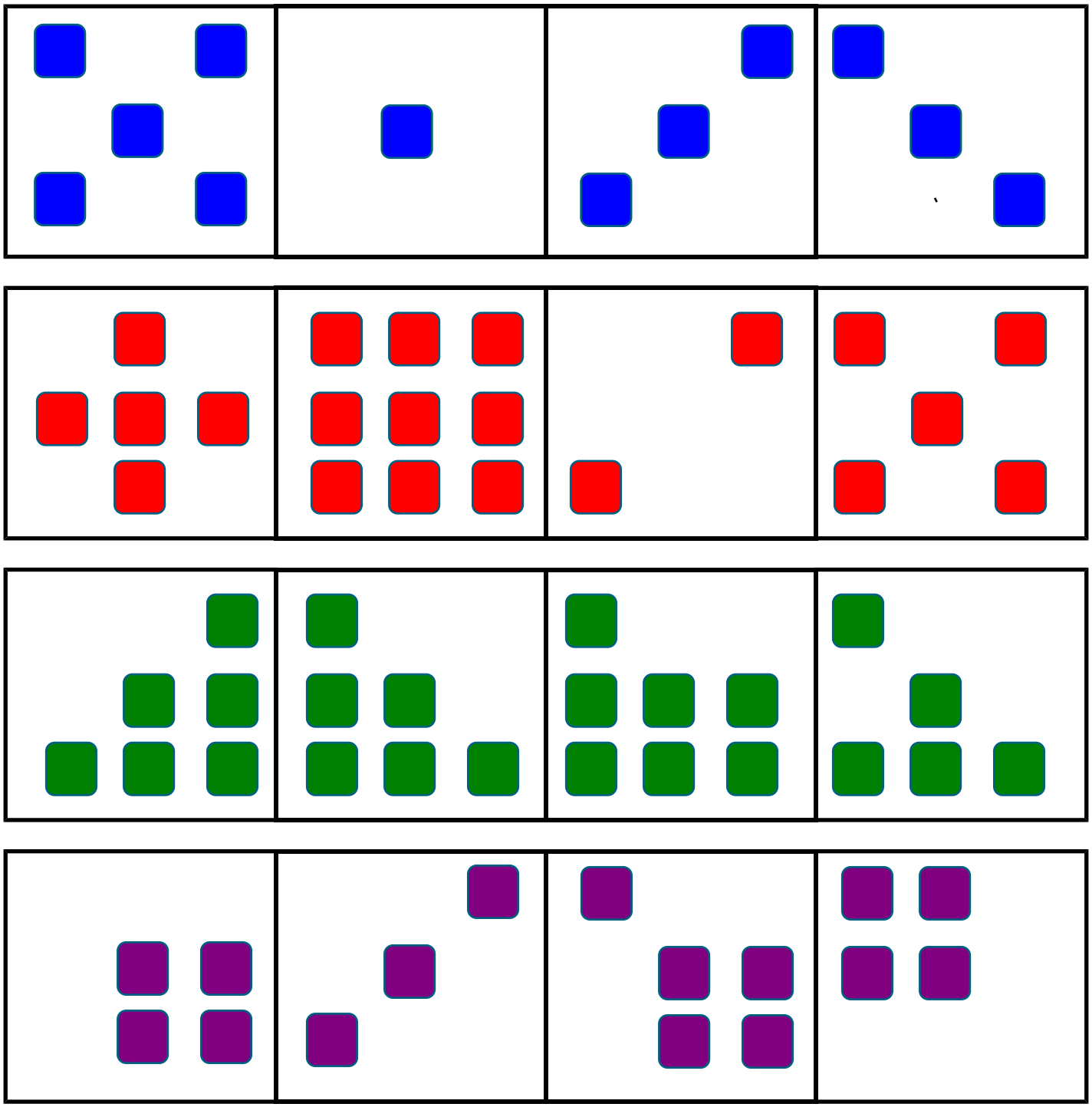

Circle the group with the most objects.
Cross out the group with the least objects.

Using a ruler to measure height

Kindergarten Measurement Worksheet

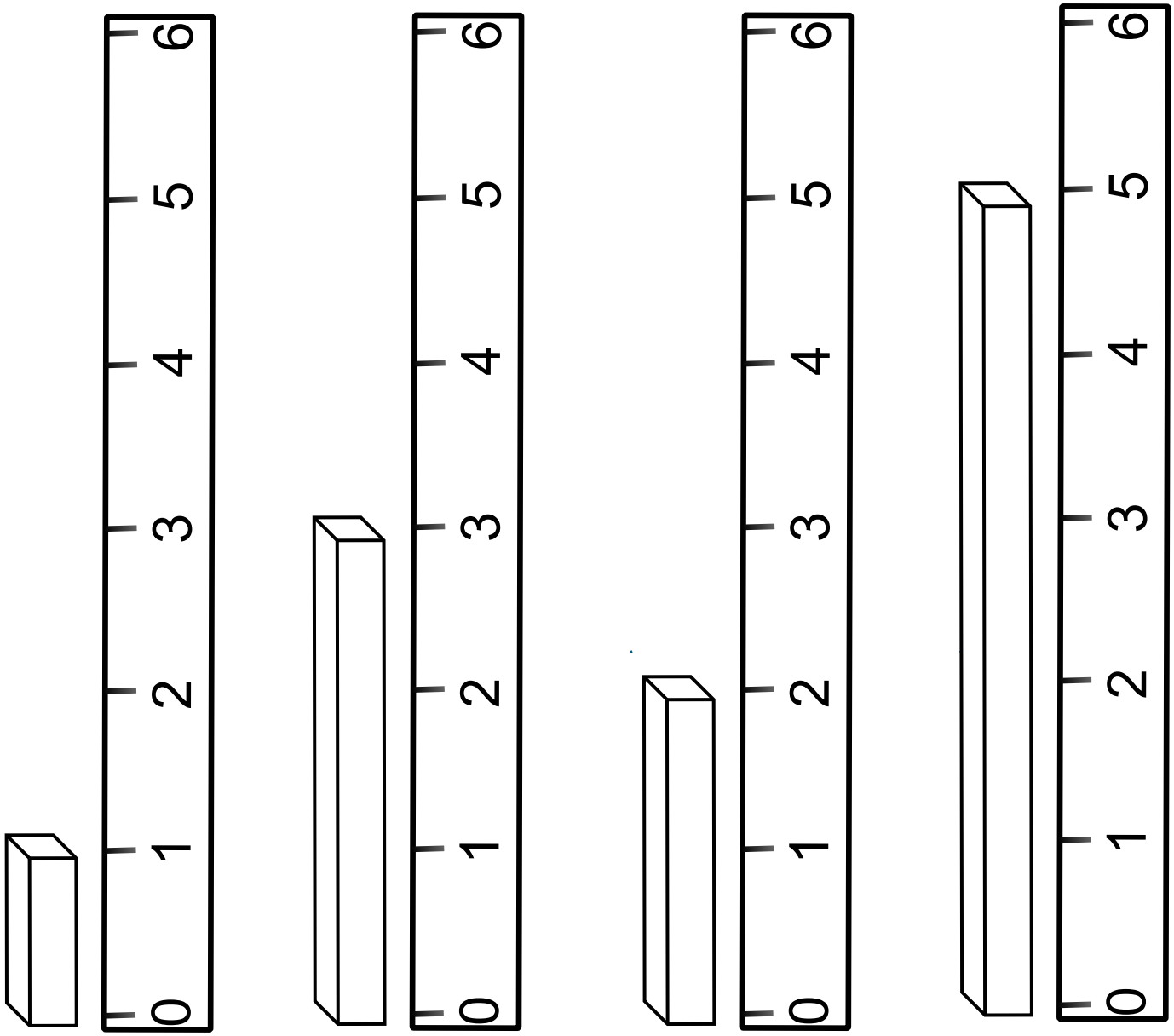

Measure the height of each block and write it in the box.